Calculating the Volume of Right Prisms

To find the volume of any right prim, calculate the area of the BASE and multiply by the height.

$\boxed{V = Bh}$, where B is the area of the base. A

1.

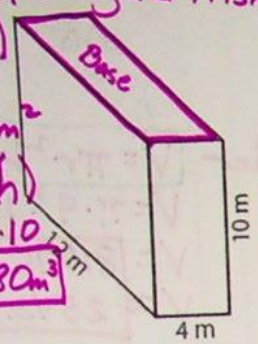

Rectangular Prism

$A = (lw)$
$A = 12 \cdot 4$
$A = 48\ m^2$
$V = Bh$
$V = 48 \cdot 10$
$V = \boxed{480\ m^3}$

2.

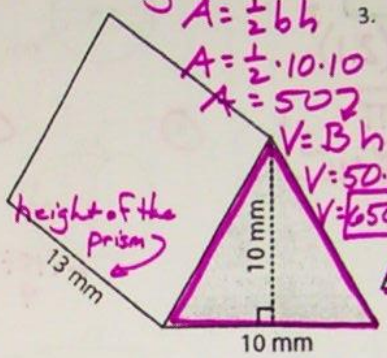

Triangular Prism

$A = \frac{1}{2}bh$
$A = \frac{1}{2} \cdot 10 \cdot 10$
$A = 50$
$V = Bh$
$V = 50 \cdot 13$
$V = \boxed{650\ mm^3}$

3.

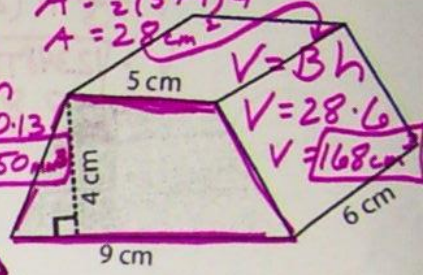

Trapezoidal Prism

$A = \frac{1}{2}(b_1 + b_2)h$
$A = \frac{1}{2}(5+9)4$
$A = 28\ cm^2$
$V = Bh$
$V = 28 \cdot 6$
$V = \boxed{168\ cm^3}$

4.

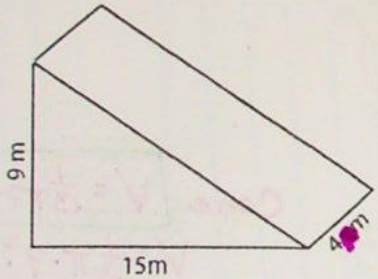

5.

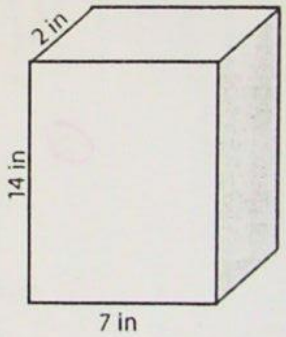

6.

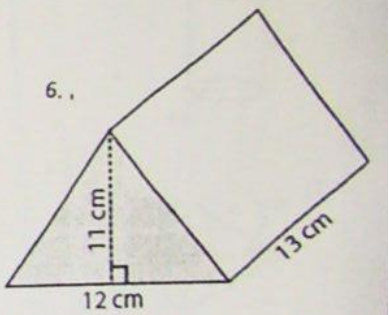

7.

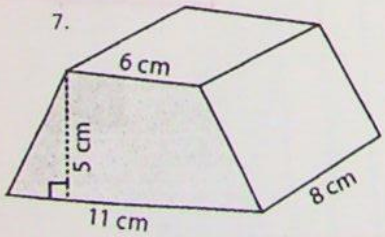

8.

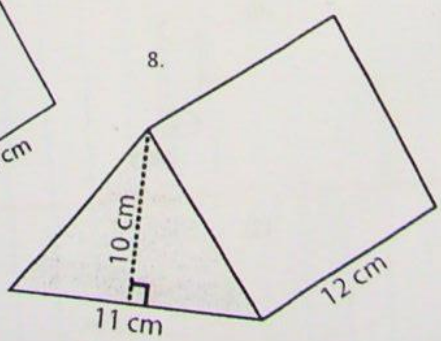

9.

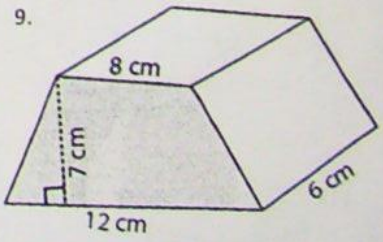

8th Grade Common Core

Name_____

Volume Practice

$\pi \approx 3.14$

Date_____ Period____

Find the volume of each figure. Round to the nearest tenth.

Leave your answer in terms of π where applicable & then round to the nearest tenth.

1)

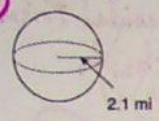

Sphere

$V = \frac{4}{3}\pi r^3$

$V = \frac{4}{3}\pi (2.1)^3$

$V = 12.348\pi$

$\approx 38.8 \text{ mi}^3$

2)

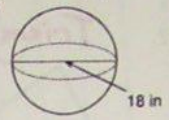

3)

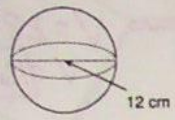

4)

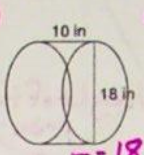

$r = 18 \div 2$

9

Cylinder $V = \pi r^2 h$

$V = \pi \cdot 9^2 \cdot 10$

$V = 810\pi$

$V \approx 2543.4 \text{ in}^3$

5)

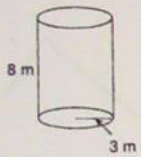

6)

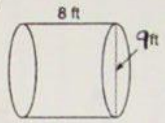

7)

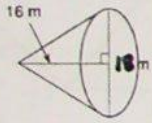

8)

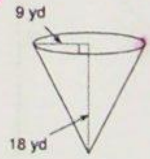

Cone $V = \frac{1}{3}\pi r^2 h$

$V = \frac{1}{3}\pi \cdot 9^2 \cdot 18$

$V = 486\pi$

$\approx 1526.0 \text{ yd}^3$

9)

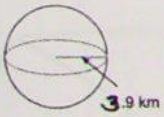

10)

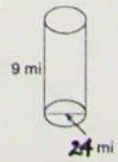

11)

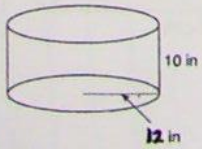

12)

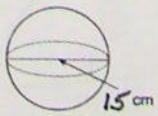

2014 Kuta Software LLC. All rights reserved. Made with Infinite Pre-Algebra.